What is Leftover?

Name _____

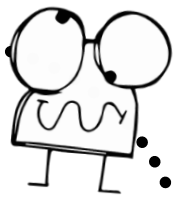

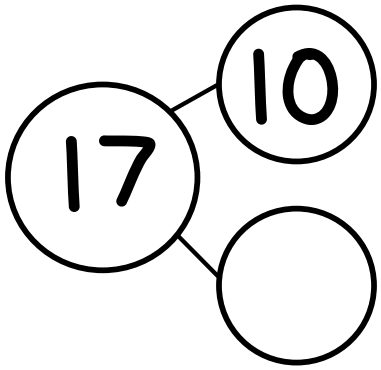

17 = 10 + ____

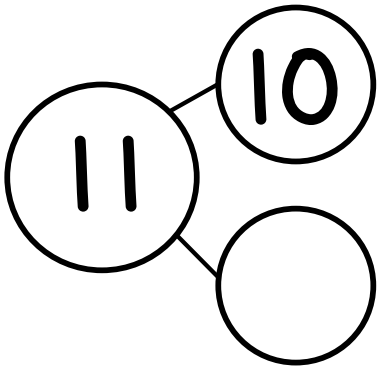

11 = 10 + ____

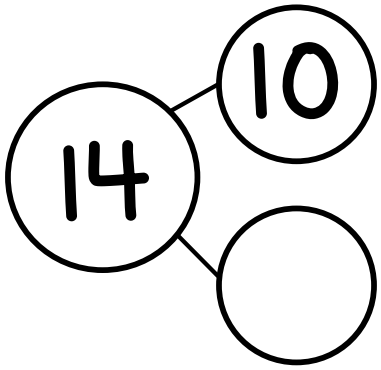

14 = 10 + ____

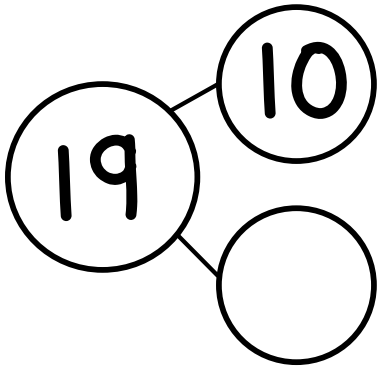

19 = 10 + ____

K.NBT.1

What is Leftover?

Name _____

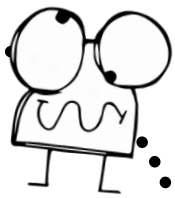

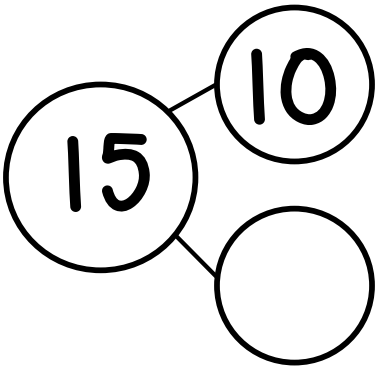

15 = 10 + ____

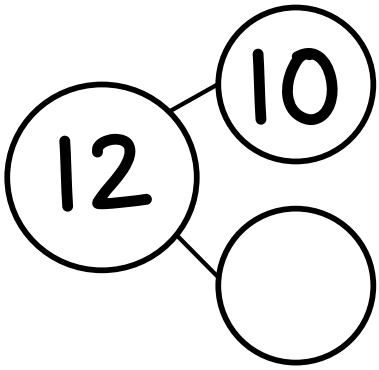

12 = 10 + ____

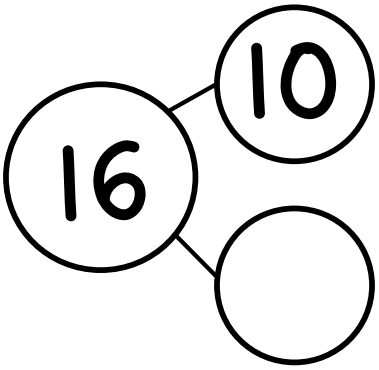

16 = 10 + ____

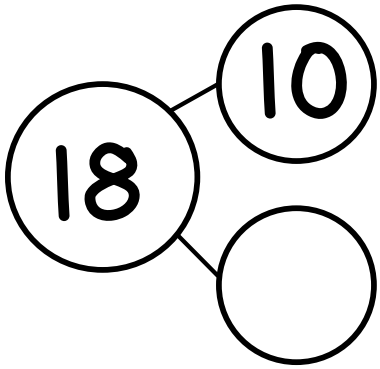

18 = 10 + ____

K.NBT.1

What is Leftover?

Name _____

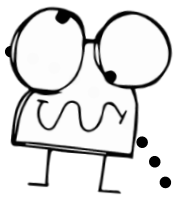

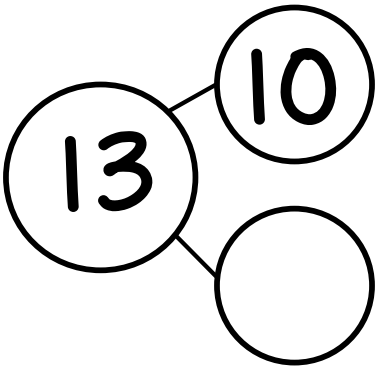

13 = 10 + ____

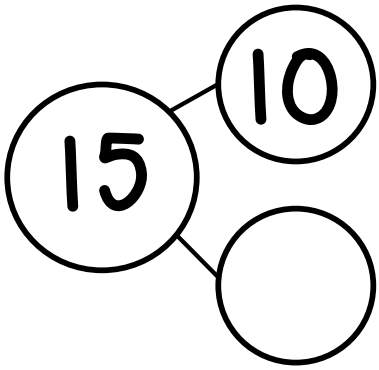

15 = 10 + ____

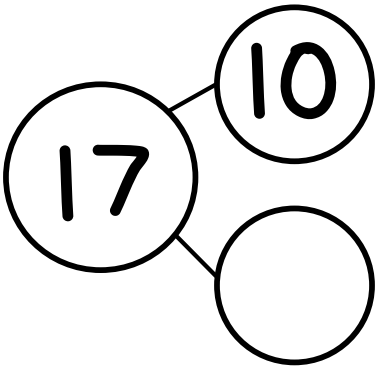

17 = 10 + ____

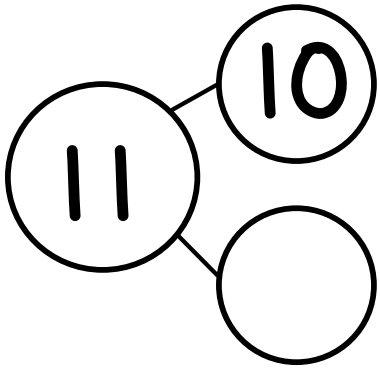

11 = 10 + ____

K.NBT.1

What is Leftover?

Name _____

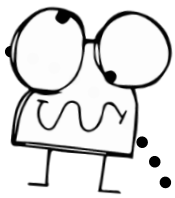

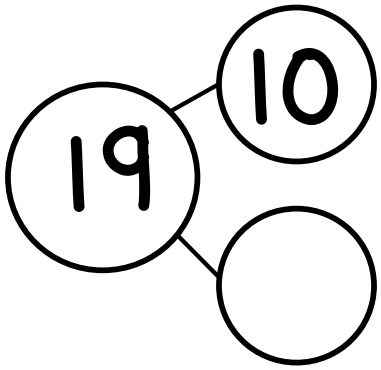

19 = 10 + ____

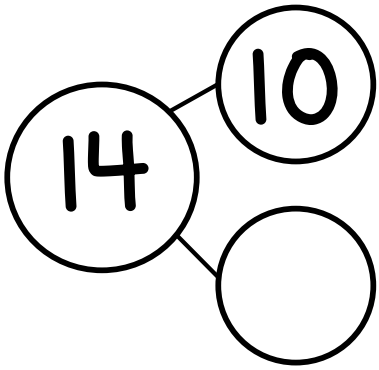

14 = 10 + ____

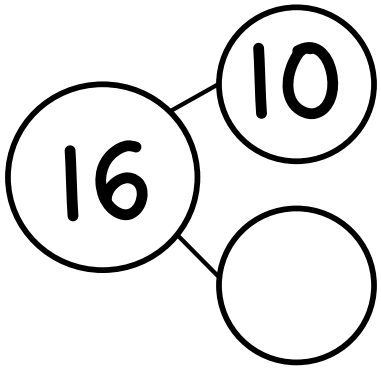

16 = 10 + ____

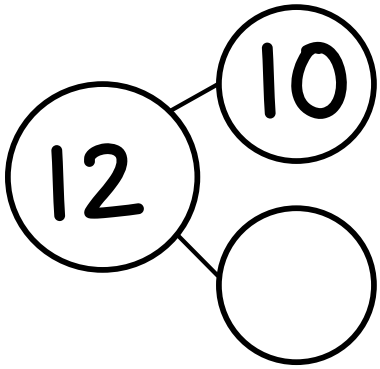

12 = 10 + ____

K.NBT.1

What is Leftover?

Name _____

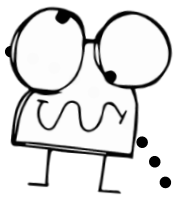

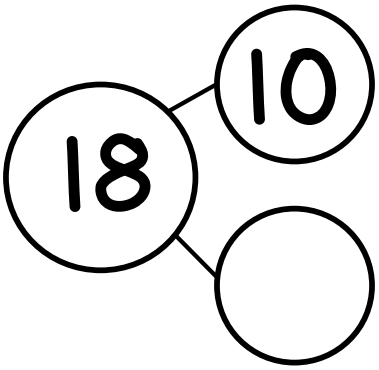

18 = 10 + ____

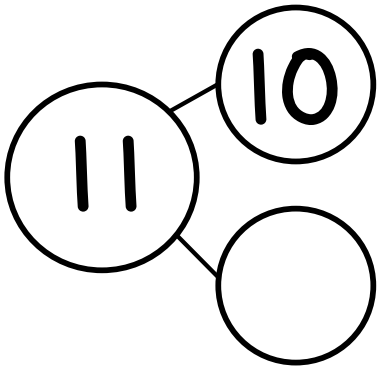

11 = 10 + ____

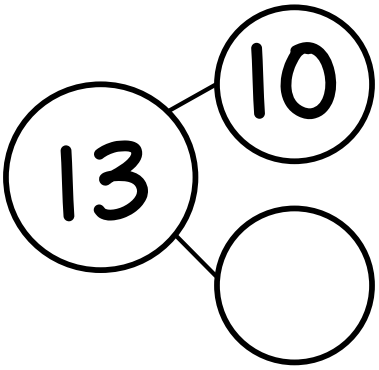

13 = 10 + ____

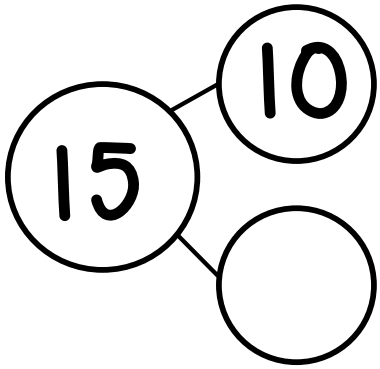

15 = 10 + ____

K.NBT.1

Special Thanks:

graphics FROM THE POND